Name _____

Another Look 2-5

Problem Solving:
Make a Table

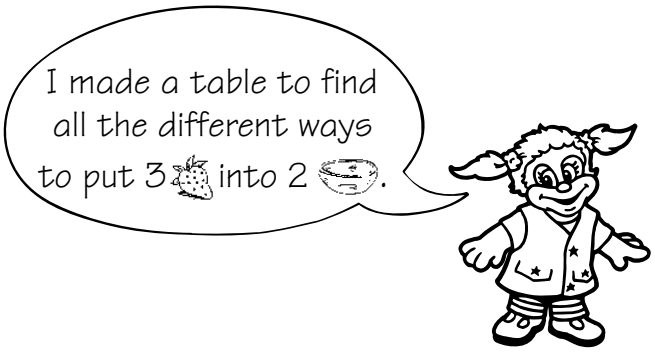

		in all
0	3	3
1	2	3
2	1	3
3	0	3

1. How many ways can you put 5 into 2 ?

		in all
0	5	5

There are _____ ways.

2. How many ways can you put 8 into 2 ?

		in all
0	8	8

There are _____ ways.

Notes for Home Your child used the strategy of making a table to solve a problem. *Home Activity:* Ask your child to tell you about the pattern in this table.

© Scott Foresman Addison Wesley 1