Name _____

Subtract with 5

Read the problems.
Look at the pictures.
Finish the number sentences.

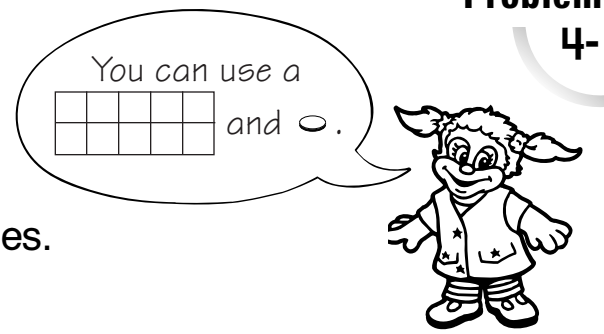

1. There are 6 in all.

   How many are in the ?

   6 − ____ = ____

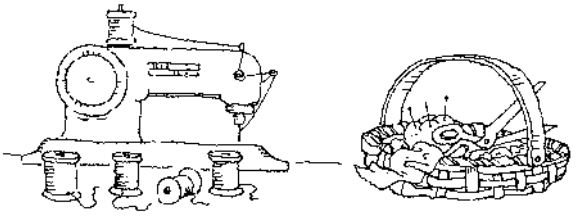

2. There were 9 in all.

   How many are in the ?

   9 − ____ = ____

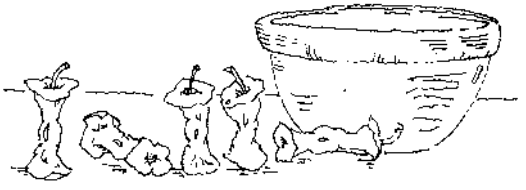

3. There are 10 in all.

   How many are in the ?

   10 − ____ = ____

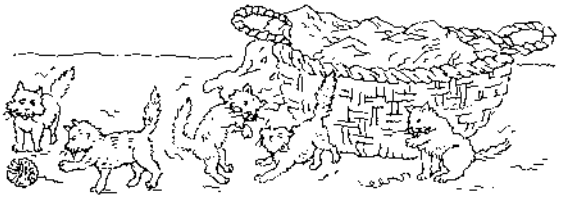

4. There are 8 in all.

   How many are in the ?

   8 − ____ = ____

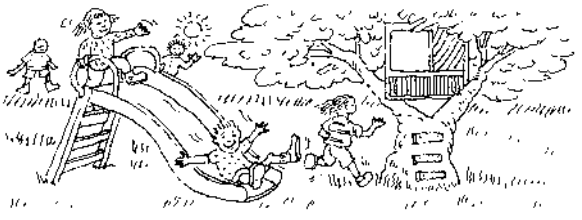

5.

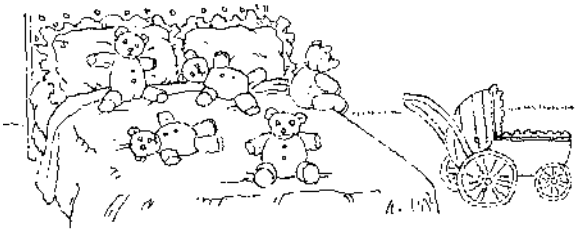

There are 7 in all.

   How many are in the ?

   7 − ____ = ____

Notes for Home Your child subtracted 5 from numbers. *Home Activity:* Ask your child to make up a math story with 12 and 5.

© Scott Foresman Addison Wesley 1