Name _____

Problem Solving 2-10

Find Missing Parts Through 10

Read. Look. Circle your answers.

8 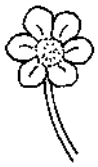 in all. 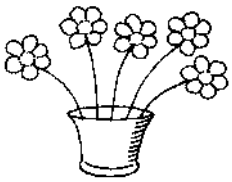

How many are missing?

2 3 4

10 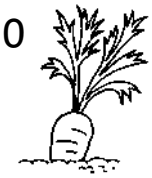 in all. 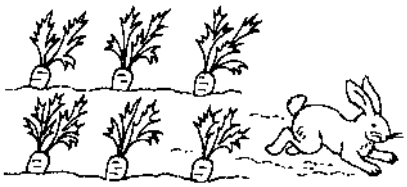

How many are missing?

6 3 4

9 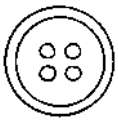 in all. 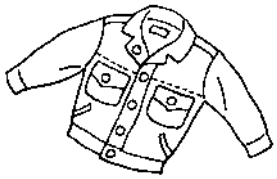

How many are missing?

3 2 1

9 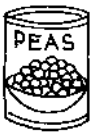

in all. 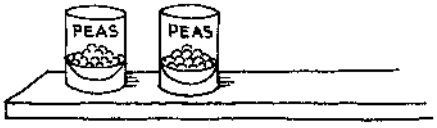

How many are missing?

8 5 7

8 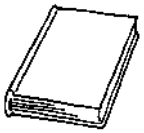 in all. 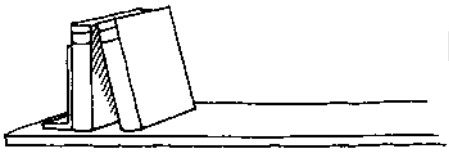

How many are missing?

6 7 8

10 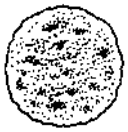 in all. 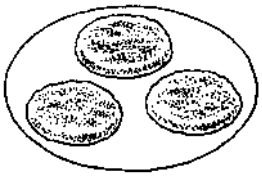

How many are missing?

5 7 4

© Scott Foresman Addison Wesley 1

Notes for Home Your child determined how many objects are missing to solve problems. *Home Activity*: Ask your child to explain his or her answers.